Name: _____

Festive Multiplication!

Multiply the items in each box.

Write your answer after the equals sign.

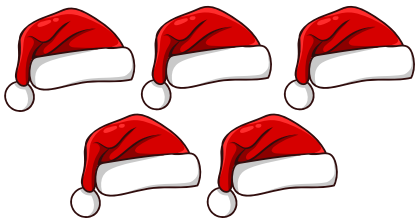 × 4 =

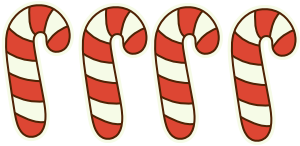 × 3 =

10 × 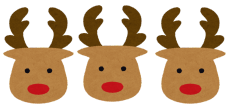 =

5 × 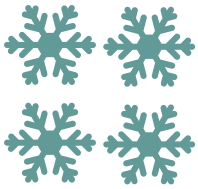 =

5 × 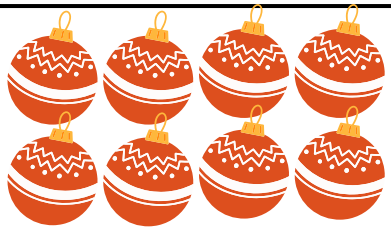 =

Name: _____

Festive Division!

In each box, divide the items on the right by the items on the left.
Write your answer after the equals sign.

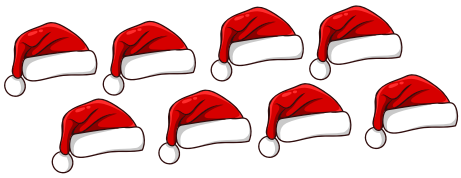 ÷ 4 =

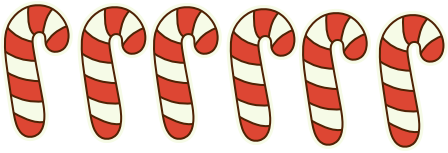 ÷ 3 =

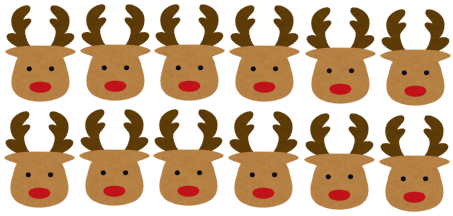 ÷ 3 =

16 ÷ 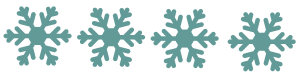 =

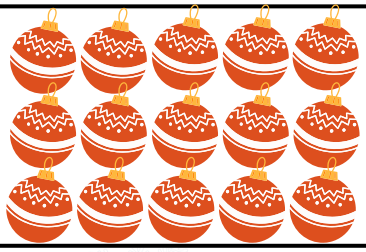 ÷ 5 =